

$$4x - 2 = 22$$

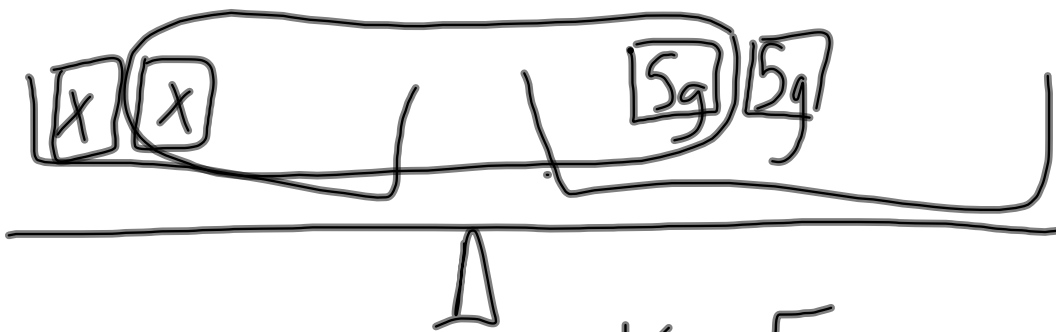


$$4x - \cancel{2} + 2 = 22 + 2$$

$$\frac{4}{4}x = \frac{24}{4}$$

$$x = 6$$

# des balances à plateaux

$$2x + 3 = 13$$

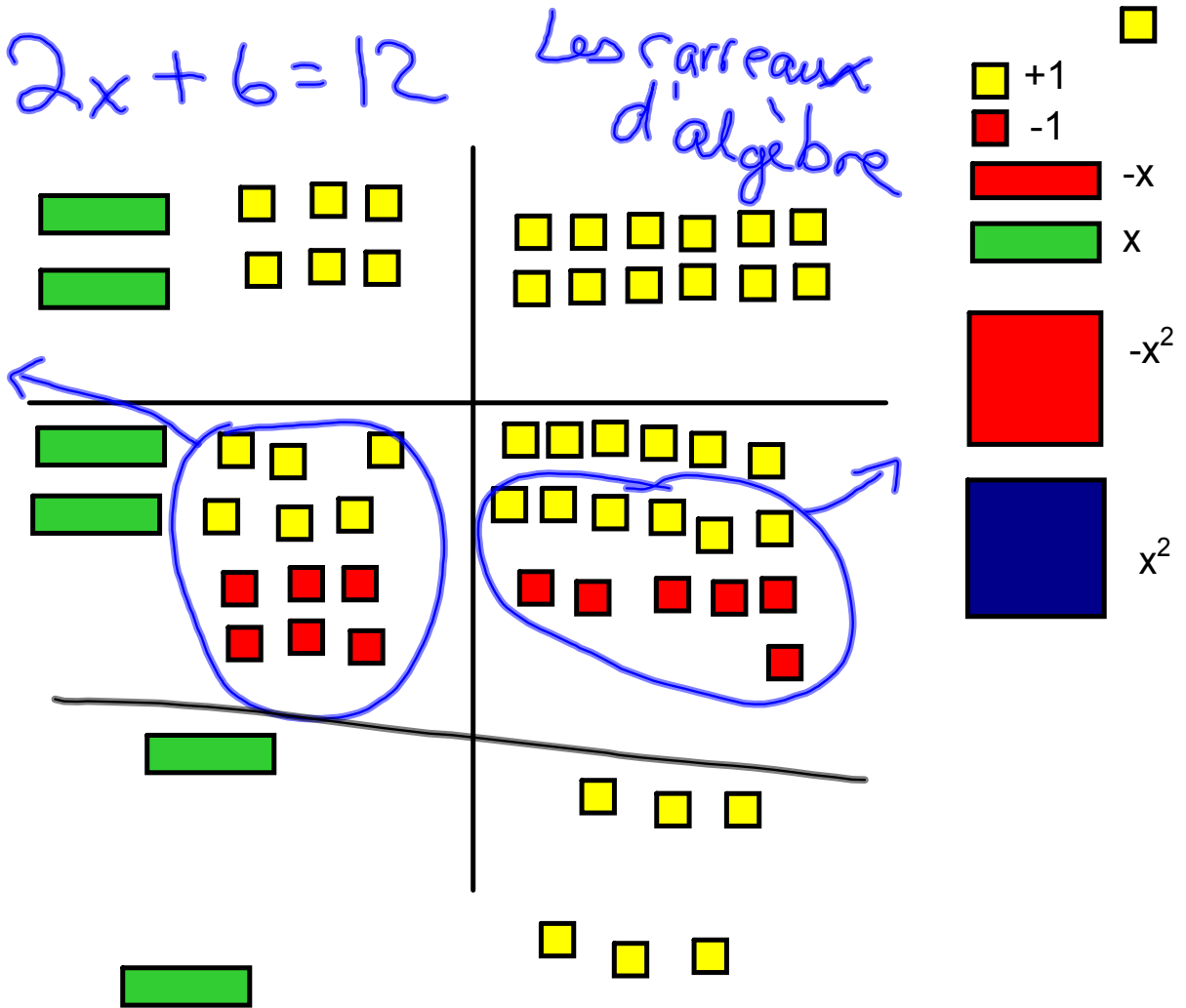


$$x = 5g$$

~

$$2x + 6 = 12$$

Les carreaux d'algèbre



Les carreaux  
d'algebre

$$4x - 4 = 12$$

• = -1  
○ = +1  
□ = x



$x = 4$

$$x + 7 = 12$$



test demain

P.251

a)  $x - 9 = -7$

$x - 9 + 9 = -7 + 9$

$x = 2$



oo

$x = 2$